Index Number:_____ SEC15/1.22m

L-Università ta' Malta

MATRICULATION AND SECONDARY EDUCATION CERTIFICATE EXAMINATIONS BOARD

SECONDARY EDUCATION CERTIFICATE LEVEL
2022 MAIN SESSION

SUBJECT:	**Geography**
PAPER NUMBER:	I
DATE:	18th May 2022
TIME:	9:00 a.m. to 11:05 a.m.

Answer **ALL** questions.

1. Examine Figure 1, the map extract for the area of Żurrieq on page 2 and answer the following questions. The map scale is of 1:25,000. The map's key/legend is given on page 3. The map contours are in metres.

   a) In which grid square is Ħal Safi located? _____ (1)

   b) Give the six-figure grid reference of the building marked with the letter **A**.

   _____ (2)

   c) Give the compass direction of Ħal Safi from Id-Daħla.

   _____ (2)

   d)

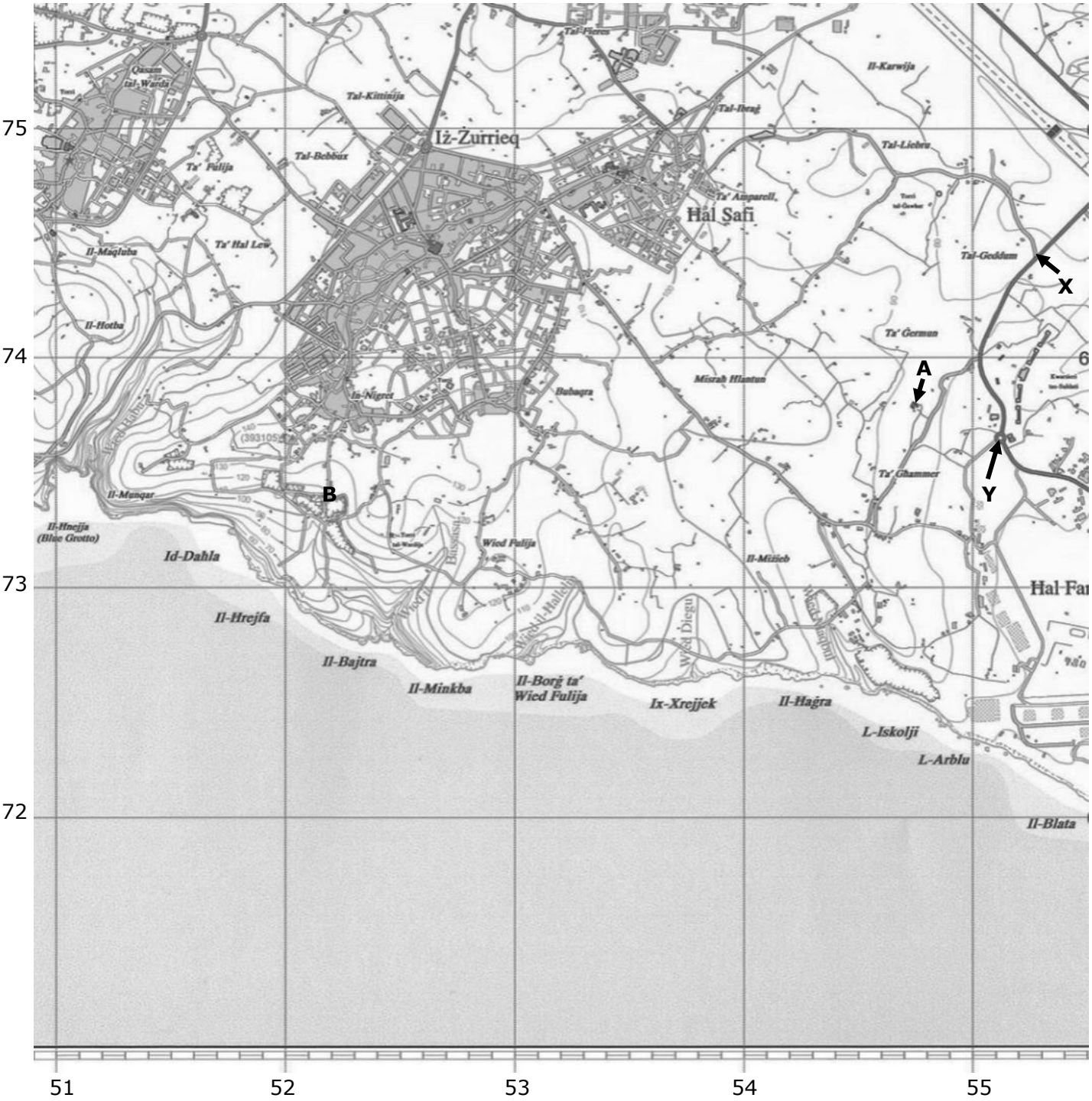

Figure 1: Map extract for iż-Żurrieq area.

(Source: Planning Authority 25A/2018/M edition.)

Underline the correct answer from those in brackets:

      i. The main economic activity in the area marked **B** is (quarrying, mining, forestry). (1)

      ii. The main economic activity to the south of Ħal Safi is (quarrying, fishing, farming). (1)

      iii. Along the coastline there are a number of (stacks, valleys, sandy beaches). (1)

      iv. The sea at id-Daħla is likely to be rough when the wind blows from the (South-west, North, North-east). (1)

   e) Estimate in kilometres the length of the stretch of road between points **X** and **Y**.

   _____ (3)

   f) Using the contour lines in Figure 1 and the key of the map on page 3 describe the topography in grid square 5173.

   _____

   _____

   _____

   _____ (4)

(Total: 16 marks)

© The MATSEC Examinations Board reserves all rights on the examination questions in all examination papers set by the said Board.

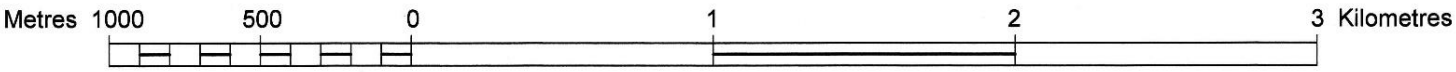

SCALE 1 : 25,000

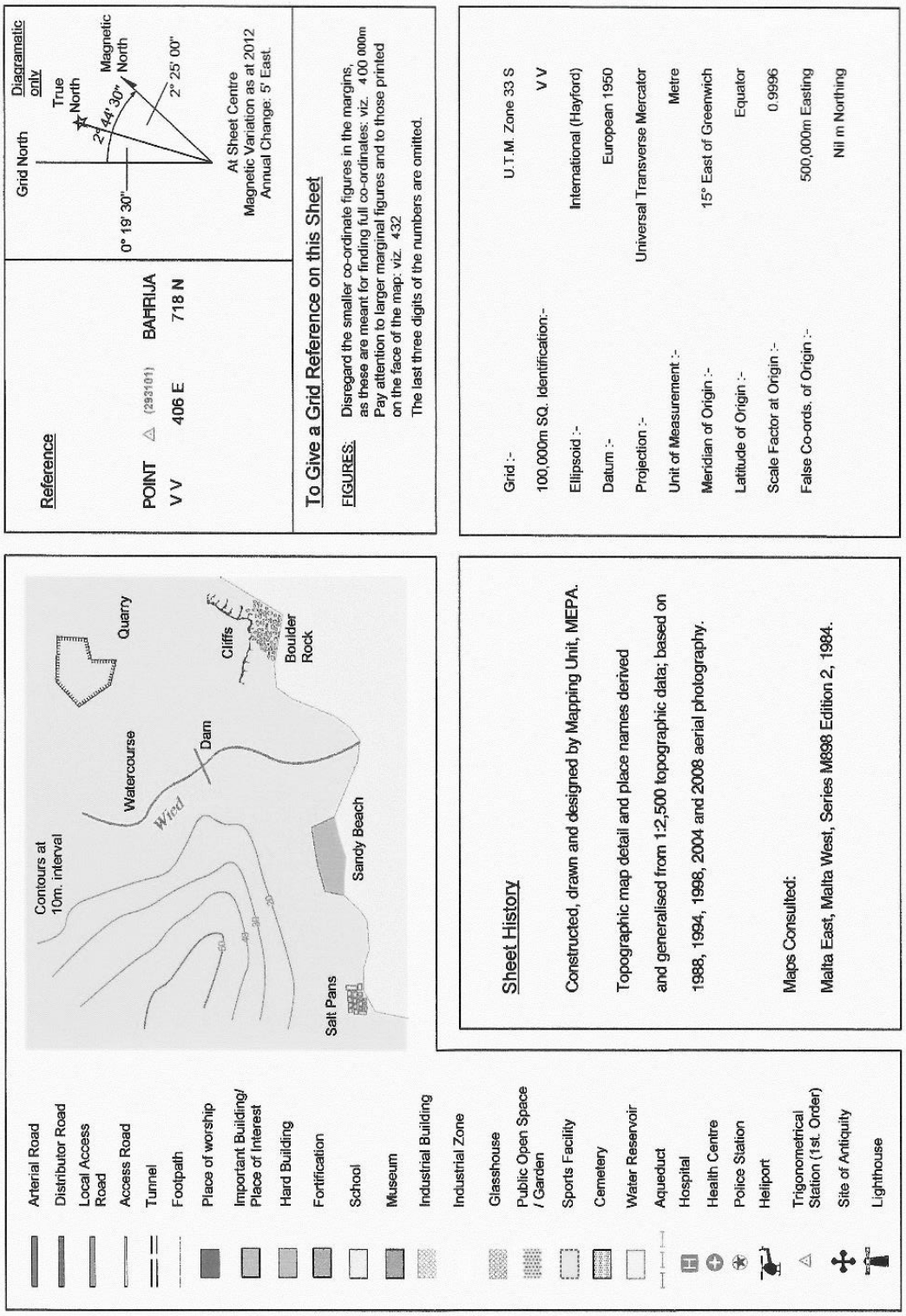

Key/Legend to Figure 1: Map extract for iż-Żurrieq area.
(Source: Planning Authority 25A/2018/M edition.)

2.

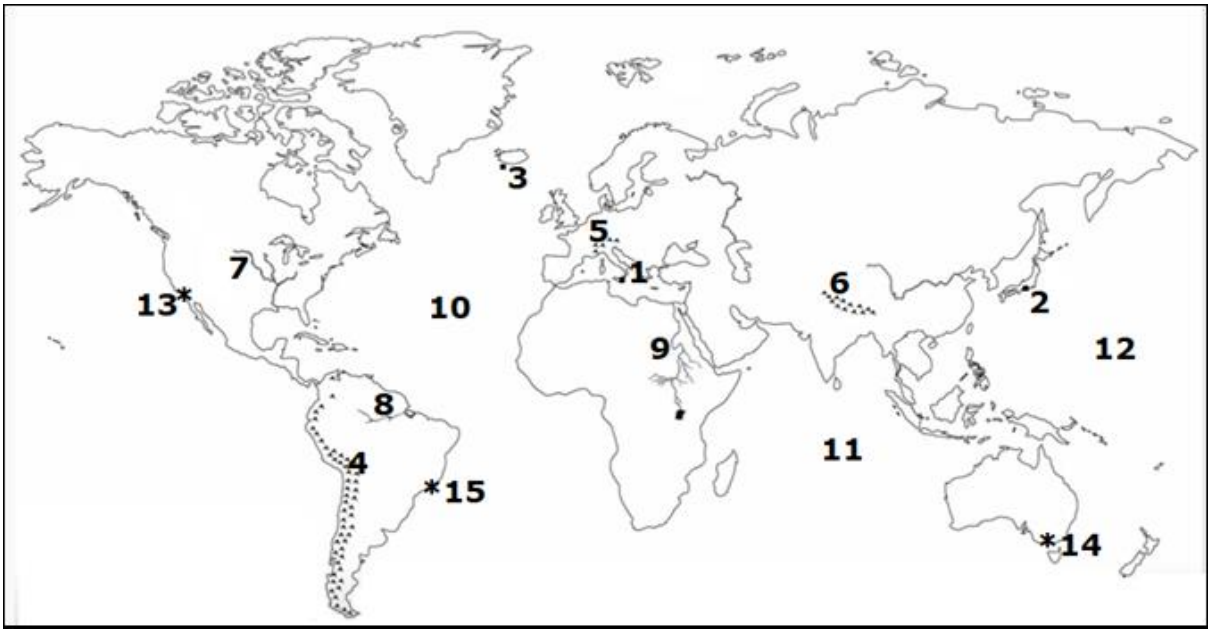

Figure 2: Map of the World.

(Source: https://blankworldmap.net)

Examine the world map in Figure 2 (page 4) and answer the following questions:

a) Name the volcanoes numbered **1** to **3**.

1		2		3	

(3)

b) Match the following fold mountains with their respective locations marked **4** to **6**.

	Alps		Andes Mountains		Himalayas

(3)

c) Match the following rivers with their respective locations marked **7** to **9**.

	Nile		Mississippi		Amazon

(3)

d) Name the oceans numbered **10** to **12**.

10		11		12	

(3)

e) Match the ports numbered with their respective location marked **13** to **15**. (3)

	Rio de Janeiro		Melbourne		Los Angeles

f) In which continent is port 15 located? _____ (1)

(Total: 16 marks)

3. Rocks are classified into three main groups. One type is sedimentary rock.

   a) Name the other **TWO** main types of rock.

   _____ _____ (2)

   b) There are many types of sedimentary rock. Name **ONE** type of sedimentary rock.

   _____ (1)

   c) Briefly explain how sedimentary rocks form.

   _____

   _____

   _____

   _____ (3)

(Total: 6 marks)

4. Flooding occurs when a river overflows its banks.

   a) Mention **TWO** factors that may cause flooding.

   _____

   _____

   _____ (2)

   b) What does flood control mean?

   _____

   _____

   _____ (2)

   c) Describe **ONE** flood control method.

   _____

   _____

   _____ (2)

(Total: 6 marks)

Please turn the page.

5. Headlands and bays are formed along coastlines made up of rocks of different hardness. Label the diagram in Figure 3 to explain the formation of headlands and bays. Use the following labels:

Hard rock	Erosion is slower on hard rock	Headland is formed on hard rock
Soft rock	Erosion is faster on soft rock	Bay is formed on soft rock

(6)

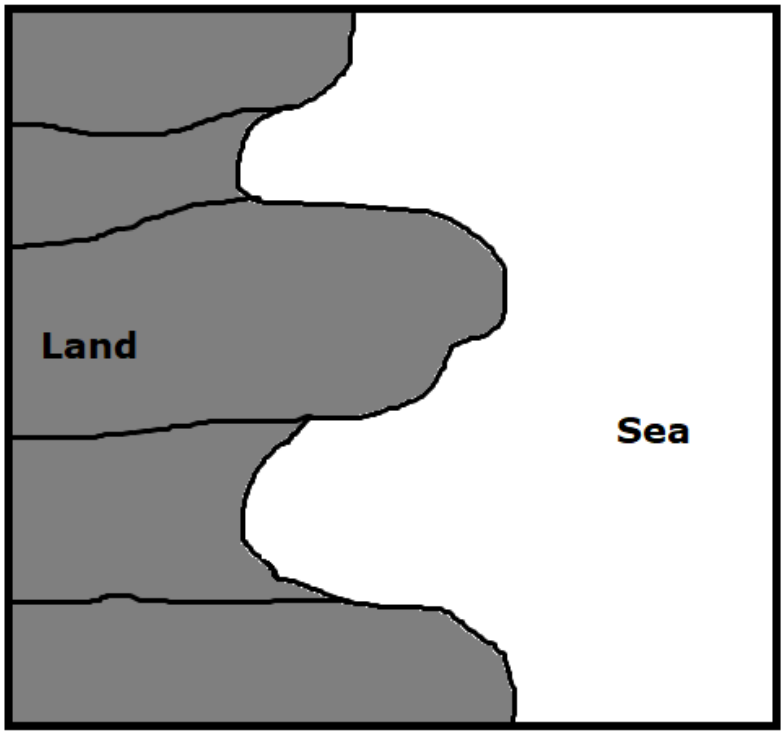

Figure 3: Headlands and bays

(Total: 6 marks)

6. The tropics experience some of the most destructive tropical storms on Earth.

   a) Define tropical storms.

   _____

   _____

   _____ (2)

b) Describe **TWO** destructive effects of a tropical storm.

_____

_____

_____ (4)

(Total: 6 marks)

7. a) List **THREE** pull factors of migration.

_____

_____

_____ (3)

b) List **THREE** push factors of migration.

_____

_____

_____ (3)

(Total: 6 marks)

8. Briefly describe **THREE** urban problems in less economically developed countries (LEDCs).

_____

_____

_____ (6)

(Total: 6 marks)

9. a) Briefly explain footloose industries.

_____

_____

_____ (4)

This question continues on next page.

b) Give an example of an area where there is a concentration of footloose industries.

_____

_____ (2)

(Total: 6 marks)

10.

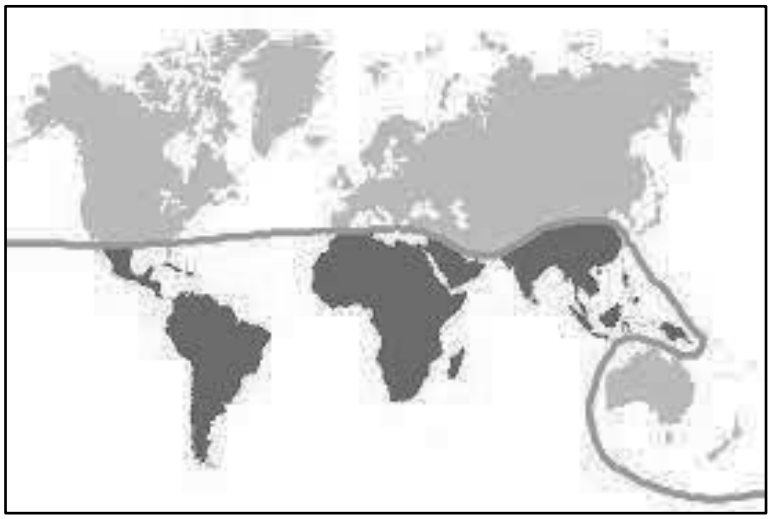

Figure 4: The North-South Divide

(Source: https://www.rgs.org)

Figure 4 shows the North-South divide on a map of the world.

a) Briefly explain the North and South divide.

_____

_____

_____

_____

_____ (4)

b) Give **ONE** example of a country that forms part of the Global North and **ONE** example of a country that forms part of the Global South.

_____

_____ (2)

(Total: 6 marks)

L-Università ta' Malta

MATRICULATION AND SECONDARY EDUCATION CERTIFICATE EXAMINATIONS BOARD

SECONDARY EDUCATION CERTIFICATE LEVEL
2022 MAIN SESSION

SUBJECT:	**Geography**
PAPER NUMBER:	IIA
DATE:	20th May 2022
TIME:	9:00 a.m. to 11:05 a.m.

Answer **any FOUR** questions.

Answers are to be written on the booklet provided.

Each question carries a total of 25 marks. Marks allocated to parts of the questions are indicated.

Good use of language and orderly presentation are important. Credit will be given for relevant illustrations. The use of non-programmable calculators and geometric instruments is permitted.

SECTION A

1. Earth makes one rotation on its own axis every 24 hours.

   a) Explain how this rotation causes day and night. Include a diagram to better explain your answer. (10)

   b) What are lines of longitude? (6)

   c) How are lines of longitude used to calculate time of day in any place on earth? (6)

   d)

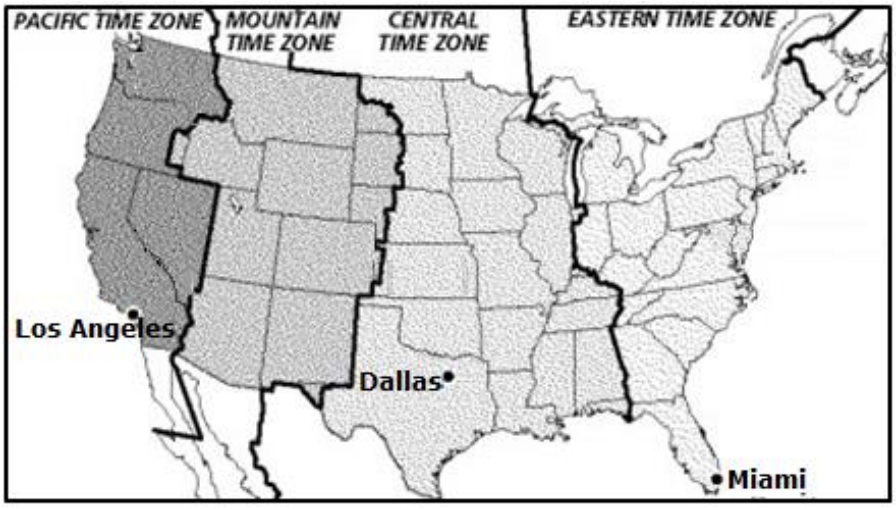

Figure 1: Time zones in the United States of America

(Source: https://www.brainly.com)

Figure 1 shows the four different time zones in the United States of America, with a one-hour difference between one time zone and the next. If the time in Los Angeles is 8 a.m., what is the time in Miami? (3)

(Total: 25 marks)

© The MATSEC Examinations Board reserves all rights on the examination questions in all examination papers set by the said Board.

2. Igneous, sedimentary and metamorphic rocks are the three main categories of rocks found on Earth.

   a) Explain how igneous and metamorphic rocks were formed. (12)

   b) Name **TWO** types of igneous rock and **TWO** types of metamorphic rock. (4)

   c) Give the meaning of: porous rocks, permeable rocks and impermeable rocks. (6)

   d) Give **ONE** example for **each** of the following: a porous rock, a permeable rock, and an impermeable rock. (3)

(Total: 25 marks)

3.

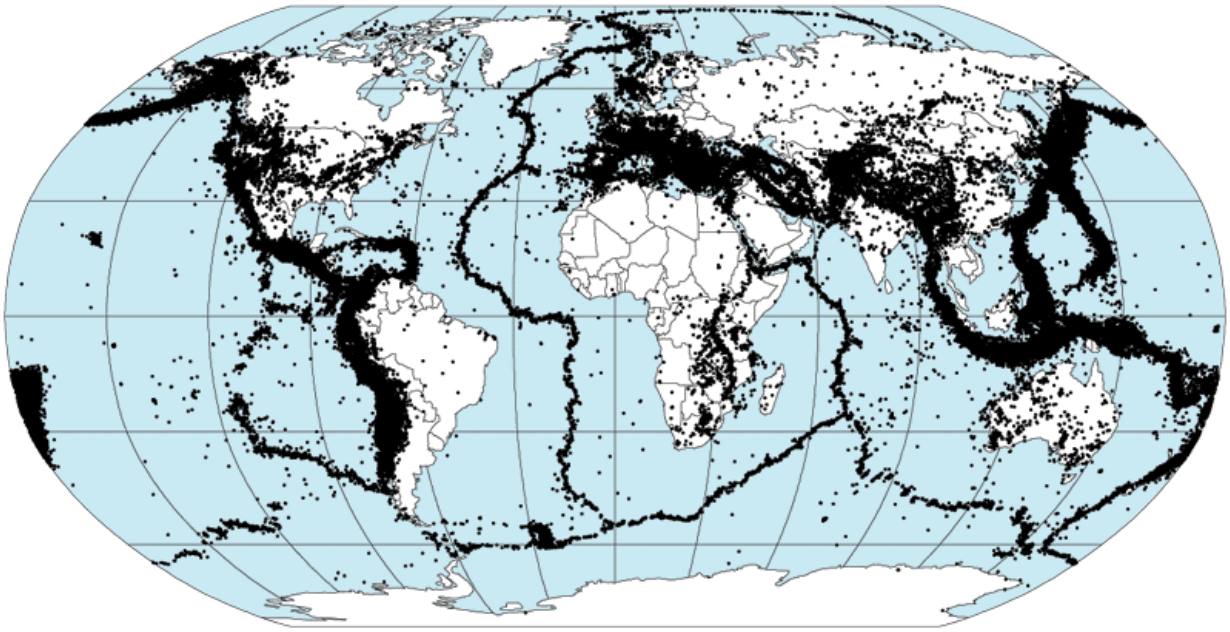

Figure 2: Distribution of seismic activity

(Source: https://www.researchgate.net)

Figure 2 shows the distribution of earthquakes around the world.

   a) Describe the internal structure of the Earth. Include a diagram to better explain your answer. (11)

   b) Describe the global distribution of major seismic (earthquake) zones. (6)

   c) Briefly explain what causes earthquakes. (8)

(Total: 25 marks)

4.

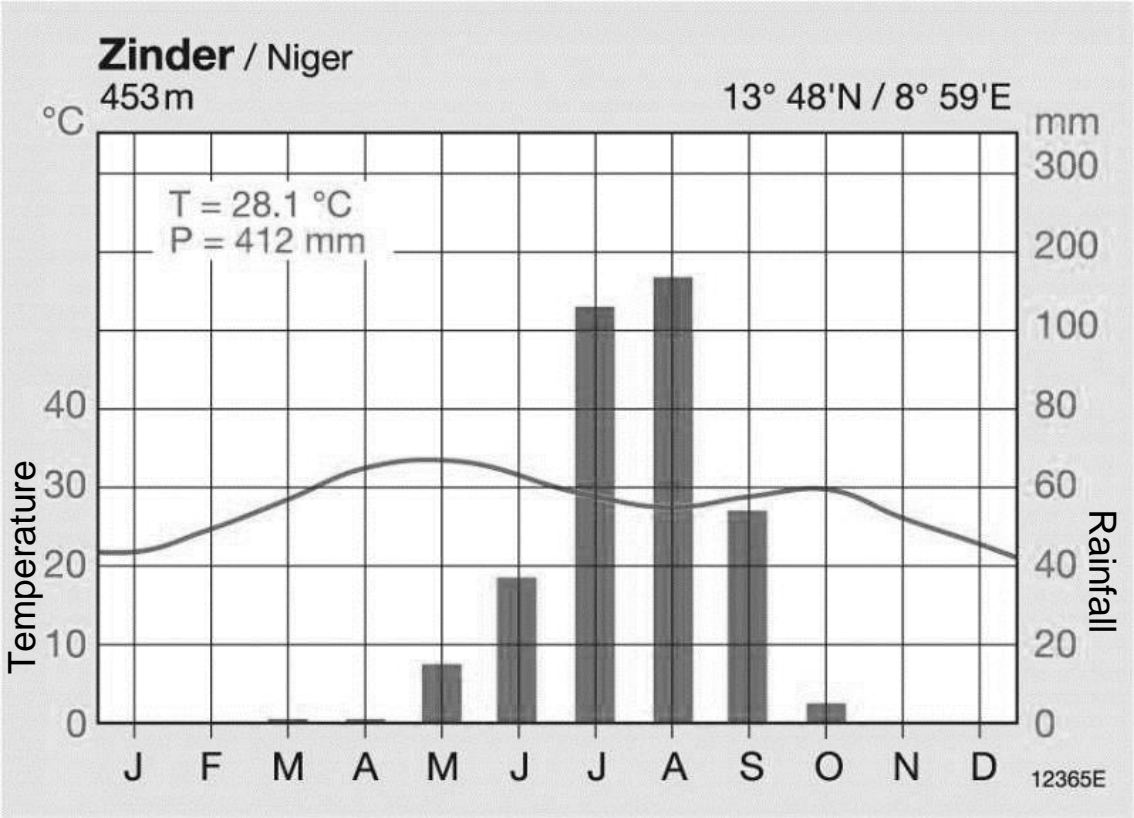

Figure 3: Climate graph for a Tropical Continental Climate

(Source: https://www.teleskola.mt)

Figure 3 is a climate graph showing the main characteristics of tropical continental climate that is typical of the tropical savanna grassland.

   a) With reference to Figure 3, describe **FIVE** features of the tropical continental climate. (10)

   b) Explain **TWO** adaptations of the savanna vegetation. (6)

   c) The Sahel region in Africa is found at the transition between the desert and savanna biomes. Describe **THREE** causes of desertification in the Sahel region. (9)

(Total: 25 marks)

Please turn the page.

SECTION B

5. The demographic transition model describes the changes in population growth rates over a period of time through four stages.

   a) Draw a sketch of the **FOUR** stages of the demographic transition model and label the following features:
      i. birth rate; and
      ii. death rate. (10)

   b) Briefly explain the birth rates and death rates in **each** stage. (8)

   c) Mention a country which is said to have entered stage 5 of the model and provide **TWO** reasons for its declining population. (7)

(Total: 25 marks)

6. a) What is a Transnational Corporation (TNC)? (5)

   b) Discuss **TWO** advantages and **TWO** disadvantages of a TNC to the host country. (16)

   c) Define the term globalisation. (4)

(Total: 25 marks)

7. a) Drilling and transportation of crude oil in Alaska involve many difficulties. Describe **TWO** of these difficulties. (4)

   b) Discuss **FOUR** impacts of the Exxon Valdez oil spill on the sea wildlife and environment. (12)

   c) Explain **THREE** impacts of sea pollution on the industry of Alaska. (9)

(Total: 25 marks)

8. Courmayeur is a mountain resort in the Alps.

   a) Briefly discuss the economic benefits that tourism brings to Courmayeur. (5)

   b) Briefly discuss **TWO** social problems created by tourism in Courmayeur. (10)

   c) Briefly discuss **TWO** negative environmental impacts that are experienced in Courmayeur because of tourism. (10)

(Total: 25 marks)

L-Università ta' Malta

MATRICULATION AND SECONDARY EDUCATION CERTIFICATE EXAMINATIONS BOARD

SECONDARY EDUCATION CERTIFICATE LEVEL
2022 MAIN SESSION

SUBJECT:	**Geography**
PAPER NUMBER:	IIB
DATE:	20th May 2022
TIME:	9:00 a.m. to 11:05 a.m.

Answer **any FOUR** questions.

Answers are to be written on the booklet provided.

Each question carries a total of 25 marks. Marks allocated to parts of the questions are indicated.

Good use of language and orderly presentation are important. Credit will be given for relevant illustrations. The use of non-programmable calculators and geometric instruments is permitted.

SECTION A

1. a)

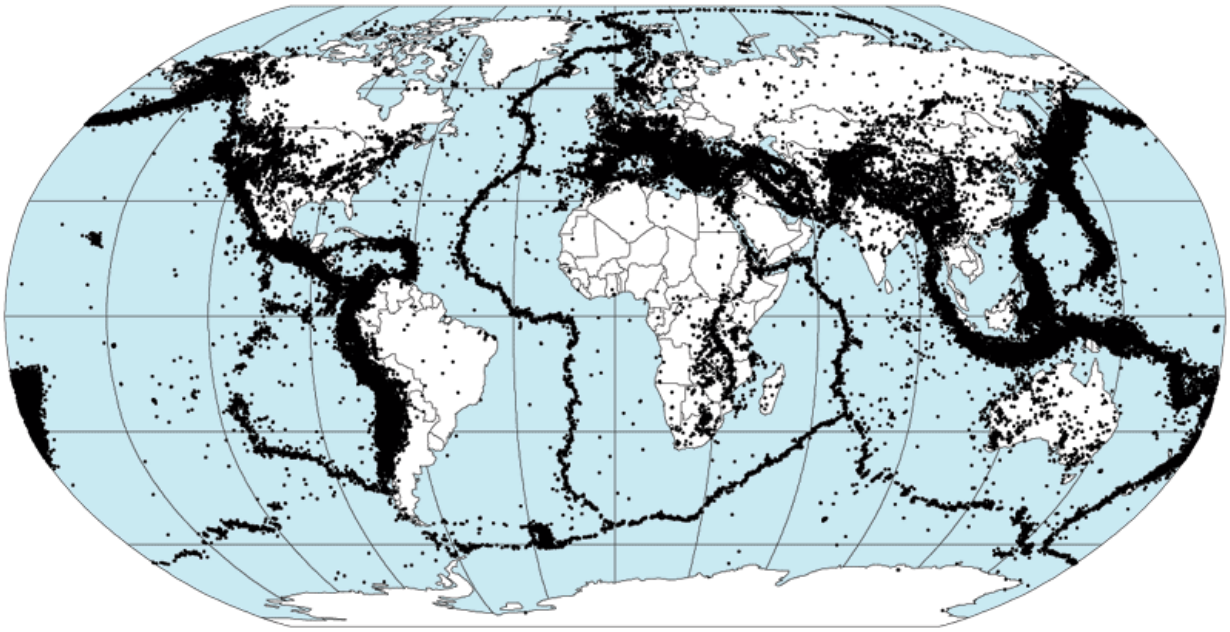

Figure 1: Distribution of seismic activity

(Source: https://www. researchgate.net)

The internal structure of the Earth consists of three main layers: the core, the mantle and the crust. Draw a well-labelled diagram to show these layers. (7)

   b) Give **TWO** characteristics of **each** layer. (6)

   c) Figure 1 shows the areas where most earthquakes occur. Name **THREE** areas where earthquakes are common. (6)

   d) Briefly explain how convection currents cause earthquakes. (6)

(Total: 25 marks)

© The MATSEC Examinations Board reserves all rights on the examination questions in all examination papers set by the said Board.

2.

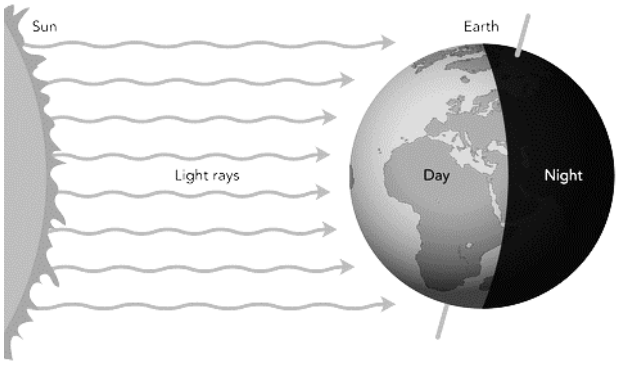

Figure 2: Day and night on Earth

(Source: https://www.blendspace.com)

Earth rotates on its own axis causing day and night, as shown in Figure 2.

a) How long does it take for Earth to make **ONE** rotation on its axis? (2)

b) With reference to Figure 2, explain how this rotation causes day and night. (8)

c) Briefly describe **THREE** characteristics of lines of longitude. (12)

d)

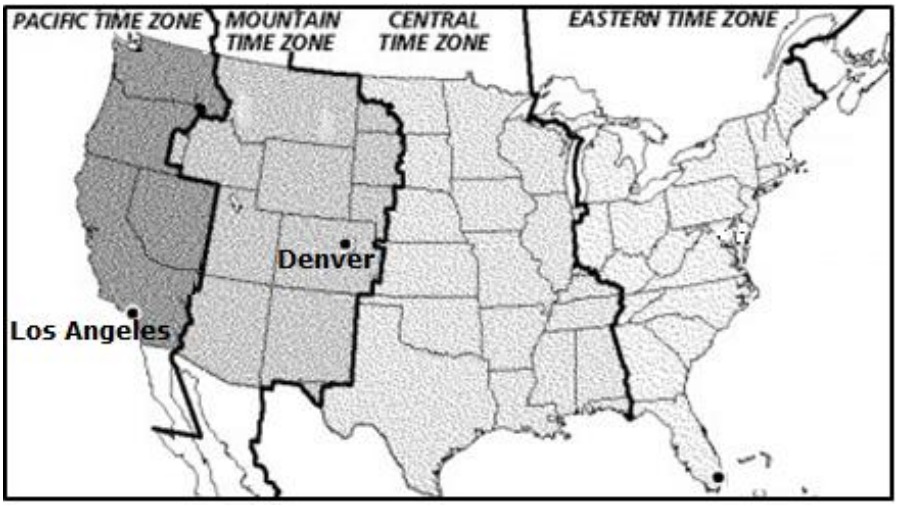

Figure 3: Time zones in the United States of America

(Source: https://www.brainly.com)

Figure 3 shows the four different time zones in the United States of America, with a one-hour difference between one time zone and the next. If the time in Los Angeles is 8 a.m., what is the time in Denver? (3)

(Total: 25 marks)

3. Igneous, sedimentary and metamorphic rocks are the three main categories of rocks found on Earth.

a) Give **THREE** characteristics of igneous rocks. (6)

b) Give **THREE** characteristics of metamorphic rocks. (6)

c) Name **TWO** types of igneous rock and **TWO** types of metamorphic rock. (4)

d) Define porous rocks, permeable rocks and impermeable rocks. (6)

e) Give **ONE** example **each** of a porous rock, a permeable rock and an impermeable rock. (3)

(Total: 25 marks)

4.

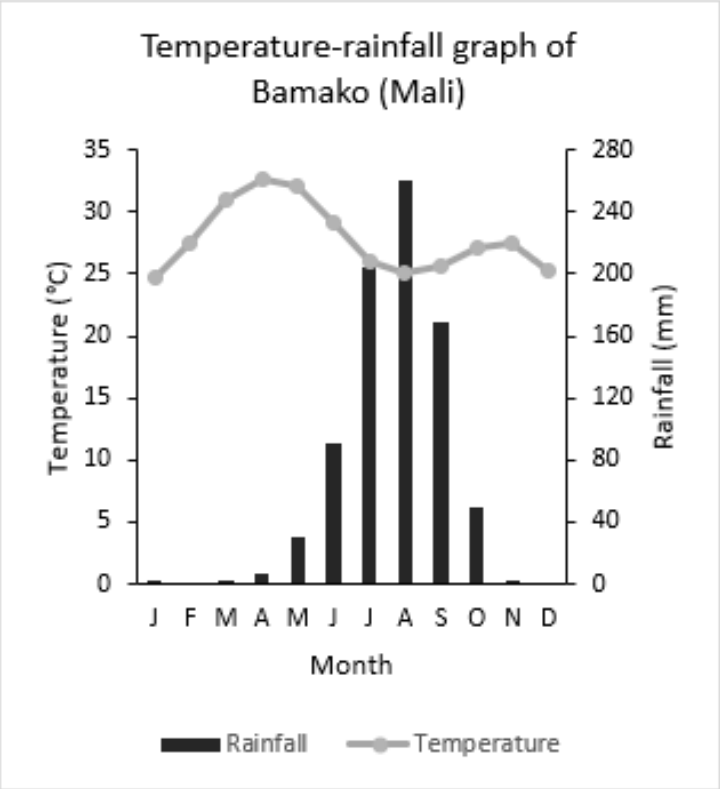

Figure 4: The temperature and rainfall graph of Bamako in Mali

(Source: https://en.climate-data.org/africa/mali/)

Figure 4 shows the climate graph of the tropical savanna grasslands of Bamako in Mali, Africa which experiences a tropical continental climate.

a) Using Figure 4, describe **FOUR** characteristics of the tropical continental climate. (8)

b) Name **ONE** region where this climate is found. (2)

c) Describe **TWO** adaptations by which the vegetation of the savanna is adapted to its climate. (6)

d) Some regions with a tropical climate are experiencing desertification. Choose **THREE** of the following factors and explain how they lead to desertification:
   i. unreliable rainfall;
   ii. climate change;
   iii. overgrazing;
   iv. overcultivation;
   v. deforestation. (9)

(Total: 25 marks)

Please turn the page.

SECTION B

5. a) What is the difference between forced and voluntary migration? (4)

   b) Mention **TWO** push factors of **ONE** named example of forced migration. (3)

   c) Describe **THREE** effects of migration on the receiving country. (9)

   d) Describe **THREE** effects of emigration in the mother country. (9)

(Total: 25 marks)

6. a) Define **each** of the following economic activities and give **ONE** example of **each**:
   i. primary industry;
   ii. secondary industry;
   iii. tertiary industry; and
   iv. quaternary industry. (12)

   b) Briefly explain how any **TWO** physical and **TWO** human factors listed in Table 1 influence the location of secondary industries. (8)

Table 1: The Physical and Human factors which influence the location of secondary industries

Physical Factors	Human Factors
Raw Materials	Labour
Natural Routes	Transport Routes
Site and Situation	Market
Climate	Financial Aid

   c) Deindustrialisation is the decline in primary and secondary industries. Explain why deindustrialisation is happening. (5)

(Total: 25 marks)

7. a) Name **THREE** different types of tourism. (3)

   b) Briefly explain **THREE** benefits of tourism. (6)

   c) Describe **FOUR** problems created by tourism in the receiving country. (12)

   d) Briefly explain **ONE** way how a host country can encourage sustainable tourism. (4)

(Total: 25 marks)

8. Less economically developed countries (LEDCs) receive aid from more economically developed countries (MEDCs).

   a) List and briefly explain **THREE** types of aid. Give **ONE** example for each. (9)

   b) Explain **TWO** advantages and **TWO** disadvantages of aid. (16)

(Total: 25 marks)